Chapter 2

ORDINAL NUMBERS

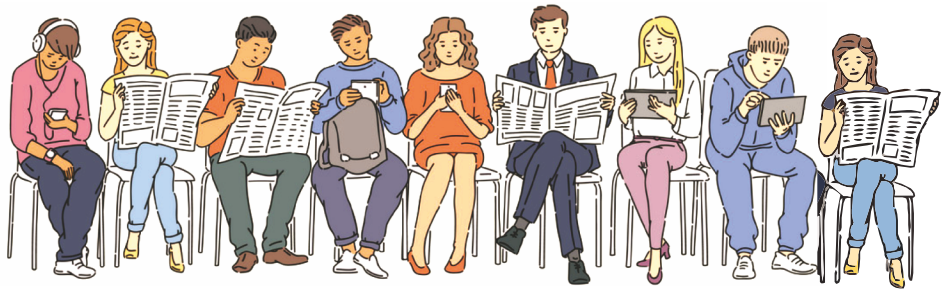

01 Some men and women are sitting in a row of chairs. None of the chairs are empty. Mr. Tarun sits on the 6th chair from the left. Mr. Tarun's chair is also 4th from the right. How many people are there in the row altogether ?

(A) 9 (B) 10 (C) 8 (D) 7

Your solution here:

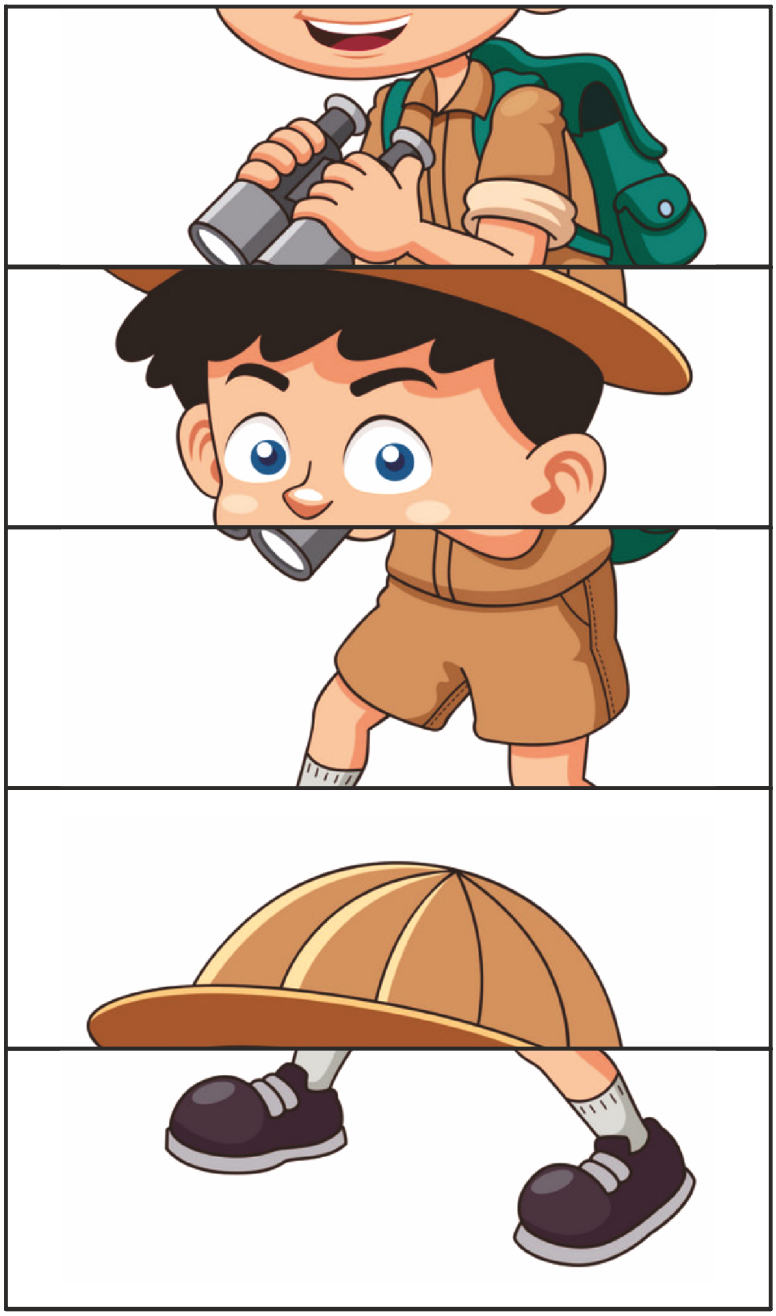

02 Write the positions from top to bottom in the space provided for the strips of a picture so as to arrange in order.

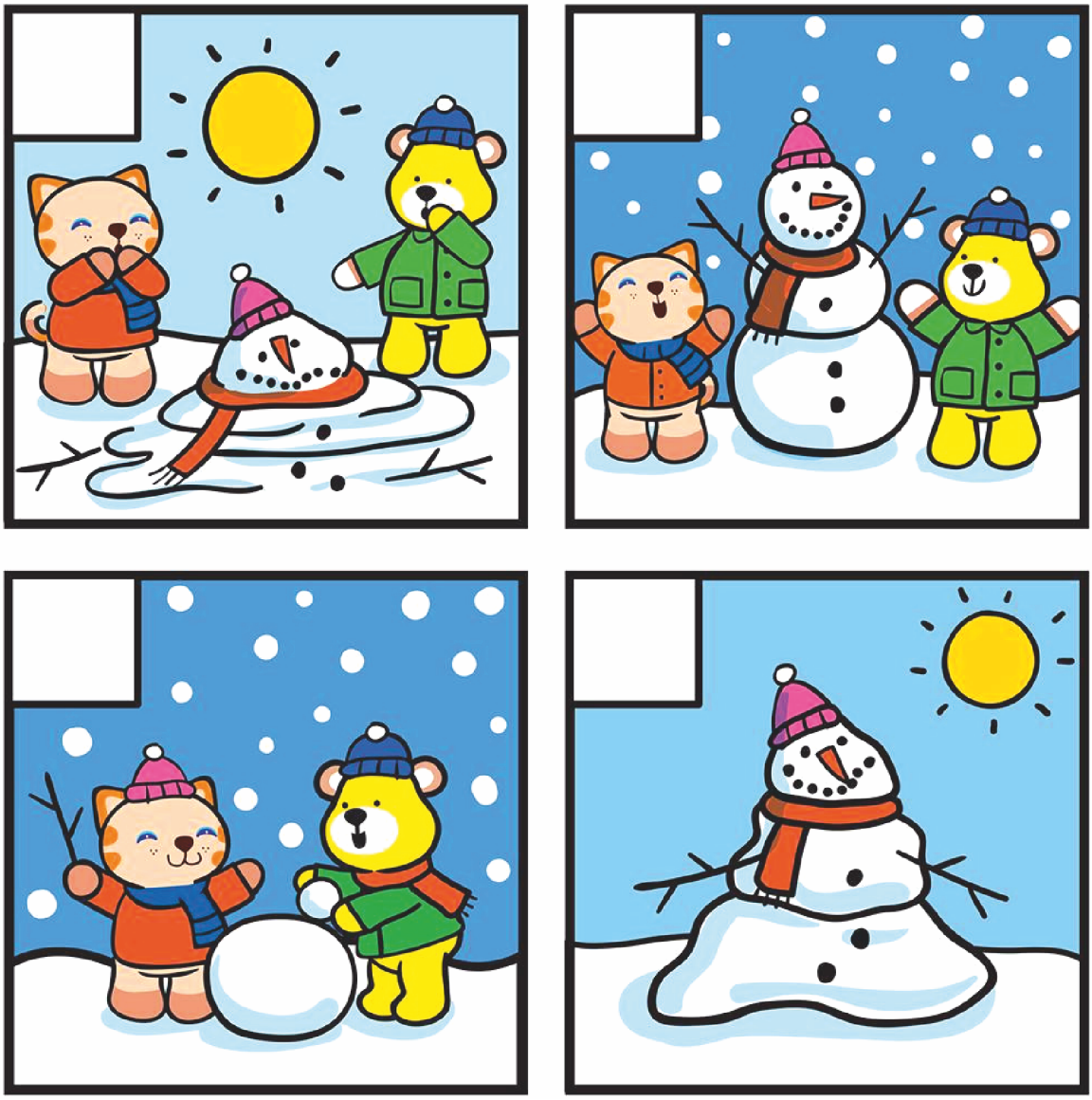

03 Put these given pictures in the right order to create a logical story. Write 1, 2, 3 and 4 in the boxes provided.

04

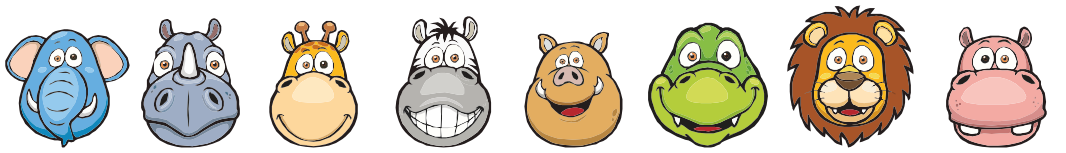

From left to right, the elephant face is in the first position, what position is the lion's face in ?

Elephant *Rhino* *Giraffe* *Zebra* *Pig* *Snake* *Lion* *Hippopotamus*

Your solution here:

05

Write each word on the correct line to put the words in order.

second	**fifth**	**seventh**	**first**	**tenth**
third	**eighth**	**sixth**	**fourth**	**ninth**

1. _____
2. _____
3. _____
4. _____
5. _____
6. _____
7. _____
8. _____
9. _____
10. _____

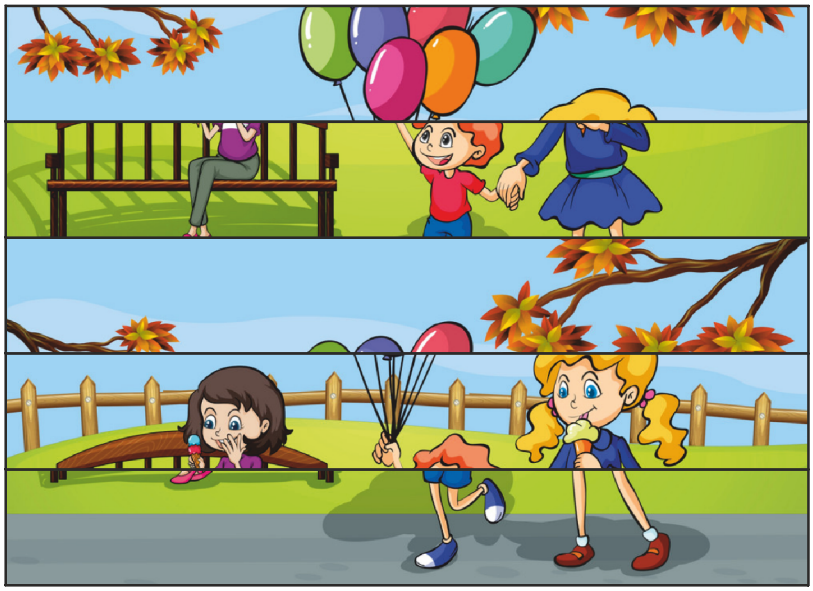

06 After arrangement of the given strips from A to E in correct order, which strip is in the third position from the top ?

A

B

C

D

E

Your solution here:

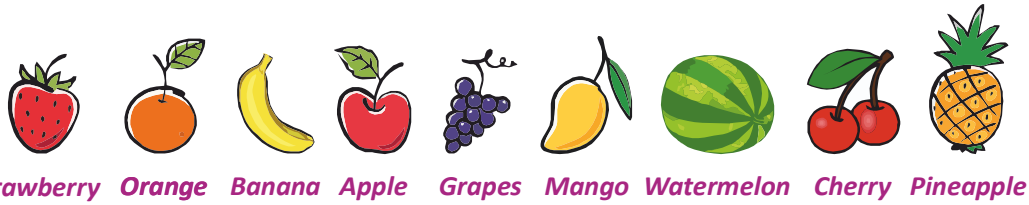

07 Circle the fruit that is 3rd from the left and 7th from the right ?

Your solution here:

08 Find and colour.

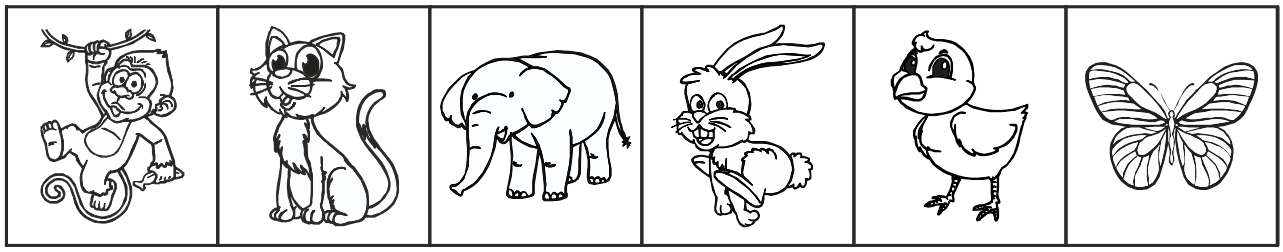

Monkey *Cat* *Elephant* *Rabbit* *Chick* *Butterfly*

If the monkey is the first animal....

a) Which animal is fourth ? _____

b) What place is the chick in ? _____

c) Which animal is 3rd ? _____

d) Colour the second animal blue. _____

e) Colour the 5th animal red. _____

f) Which animal is sixth ? _____