FIBRE TO FABRIC

01 Observe the given flow chat and identify A, B and C.

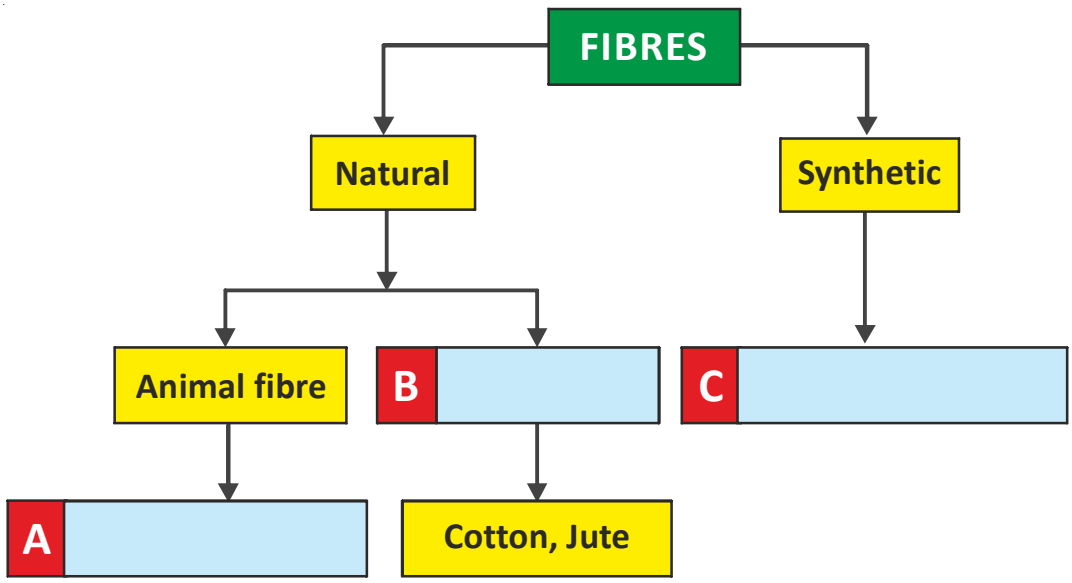

02 Observe the given figure carefully. Identify steps 'X', 'Y' and 'Z'.

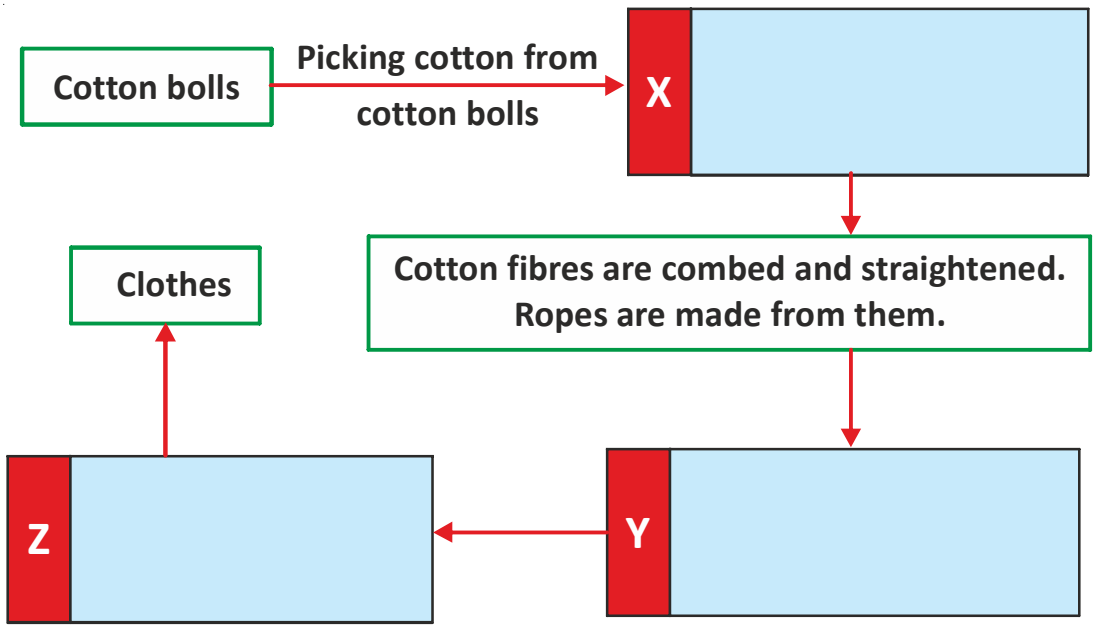

03 Classify the materials given in the box into two groups as given below.

Cotton	Silk	Flax
Wool	Fur	Jute

On burning smells like burning paper	On burning smells like burning hair

04 Using the words given below make a chain that shows the production of cotton fabric.

Bolls	Fabric	Spinning	Ginning	Yarn

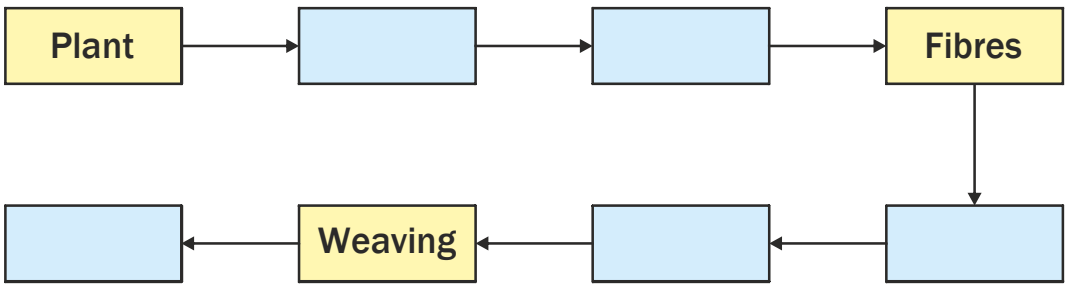

05 Look at the given figure and answer the given questions.

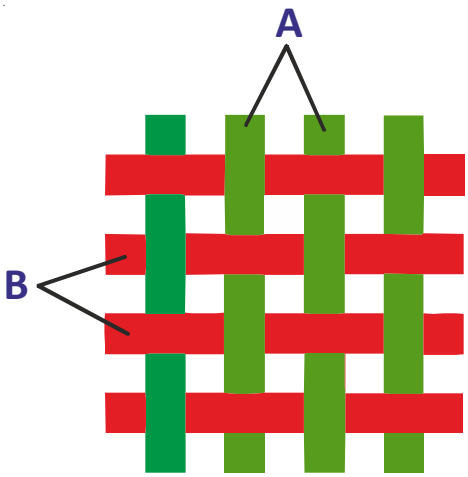

1. What is 'A' in the given figure ?
2. What is 'B' in the given figure ?
3. 'A' and 'B' in the given figure are related to

Your solution here: