## 01 Write the name of the organ system by reading its function.

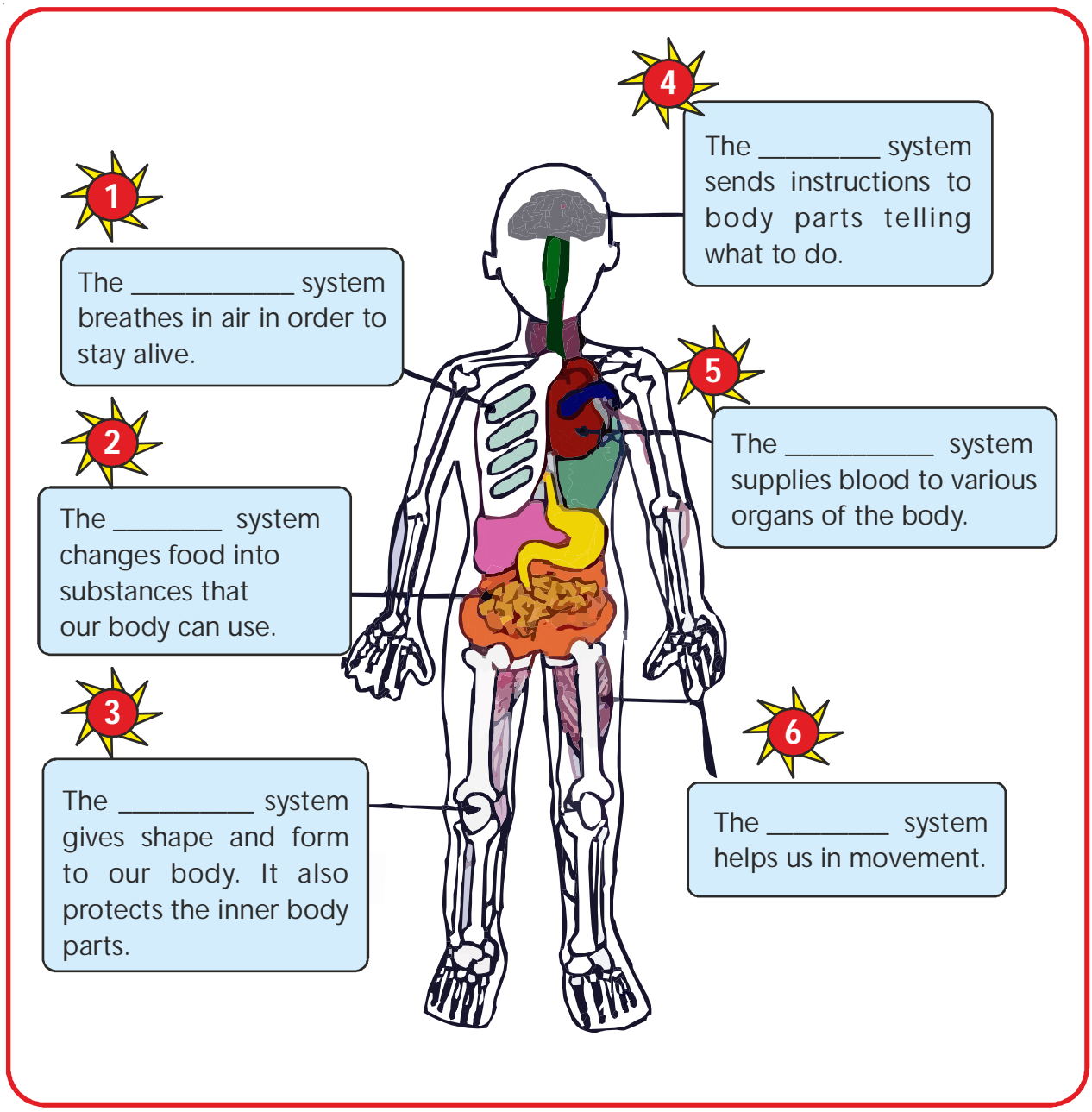

## 02 Identify the internal and the external organs and name them in the correct boxes.

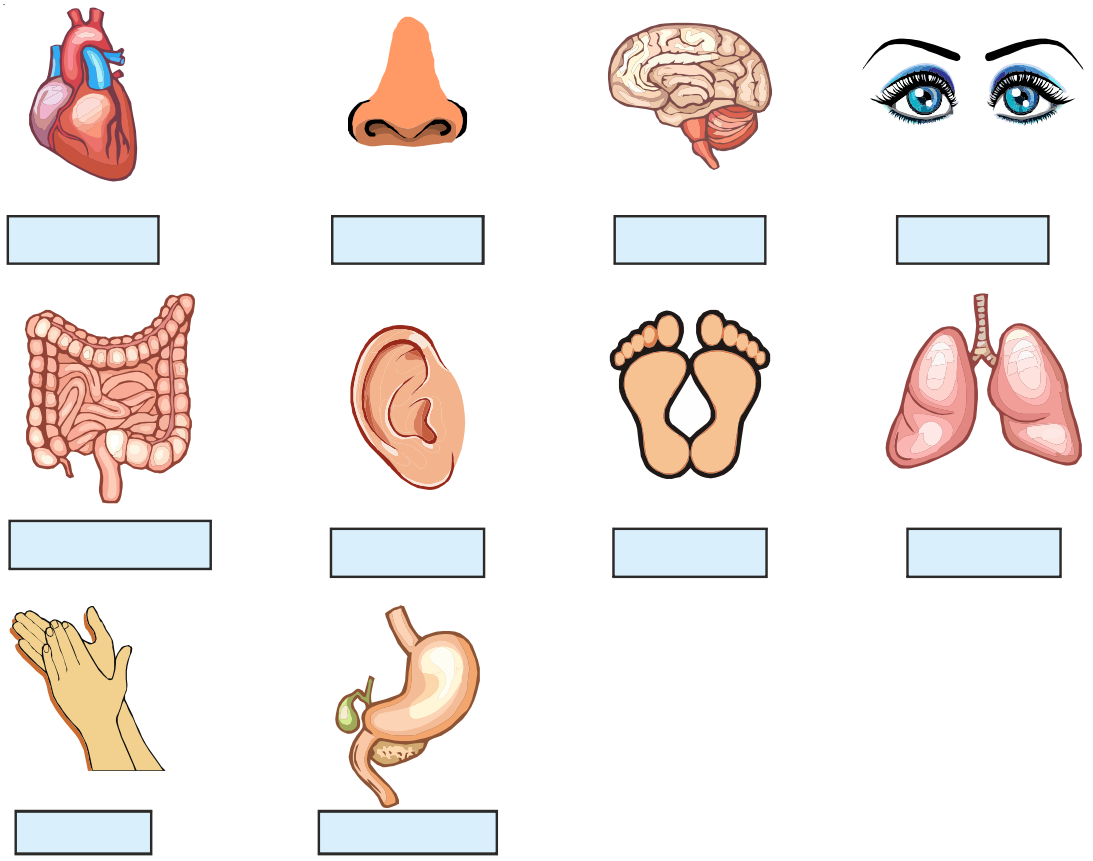

| Internal Organs | External Organs |
|---|---|
| | |
| | |
| | |
| | |
| | |

03

1.

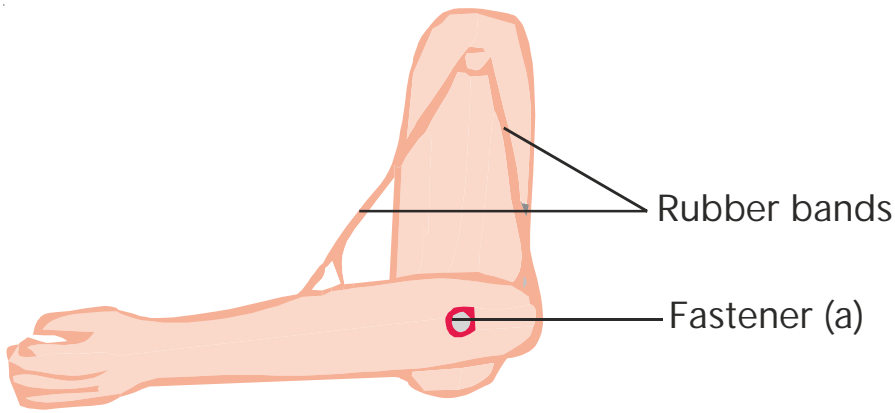

**Look at the diagram below carefully. Answer the given questions.**

(a) **Which part of our body do the rubber bands represent ?**

(b) **What is the main job of this part of our body as stated in part(a) ?**

2. **Name two types of muscles.**

Your solution here:

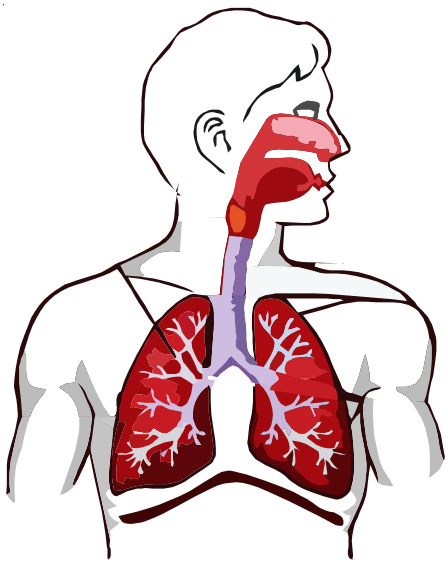

04 **Look at the diagram below carefully. Answer the given questions.**

(a) **Identify the organ system shown.**

(b) **Name two Important processes that occur in the organs.**

(c) **The organs help to remove two substances from the body. What are these organs ?**

Your solution here:

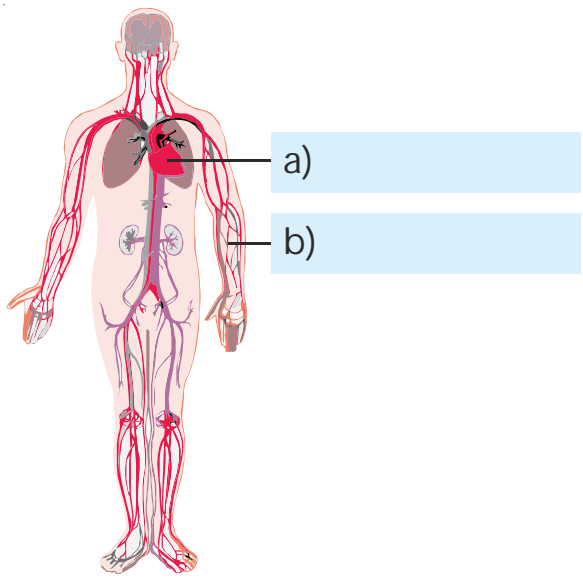

05 The _____ system carries blood to different parts of the body.

Write the names of the main organs of the circulatory system.

Name the following.

1. The organ that pumps blood to all parts of our body _____ .
2. Pipe like tubes which carry blood to all the body parts and back to the heart _____ .
3. Blood vessels that carry blood full of oxygen away from the heart to the body parts _____ .
4. The Blood vessels that carry blood without oxygen to the heart from the various body parts _____ .