01 Write the name of the organ system by reading its function.

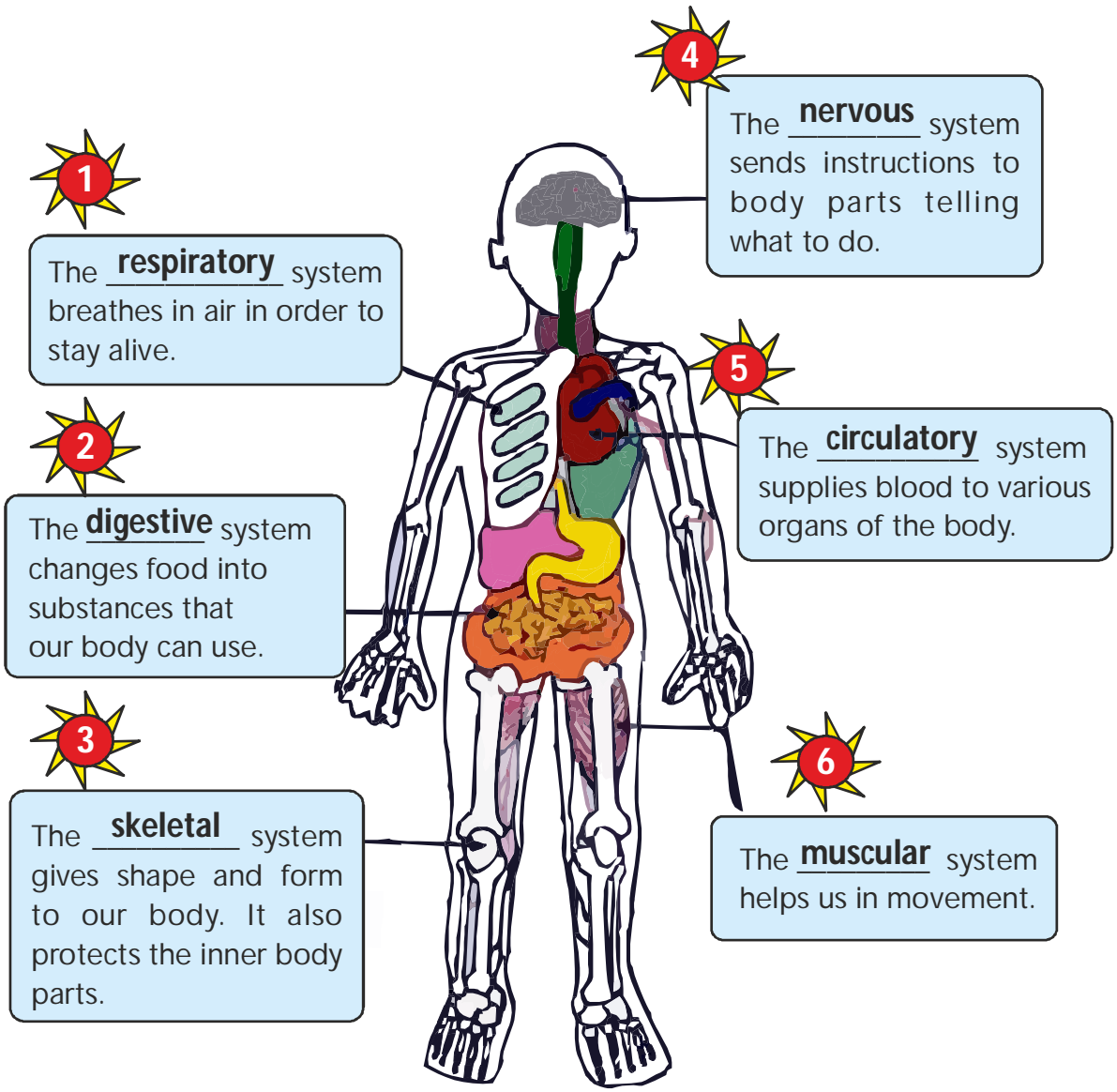

02 Identify the internal and the external organs and name them in the correct boxes.

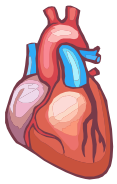

Heart

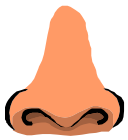

Nose

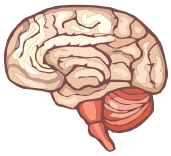

Brain

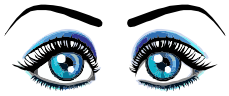

Eyes

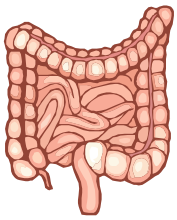

Intestine

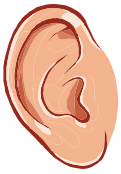

Ear

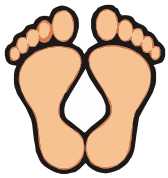

Foot

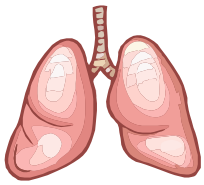

Lungs

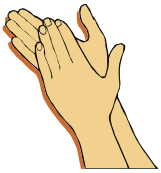

Hands

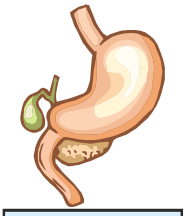

Stomach

Internal Organs	External Organs
Heart	Nose
Brain	Eyes
Intestine	Ear
Lungs	Foot
Stomach	Hands

03

1.

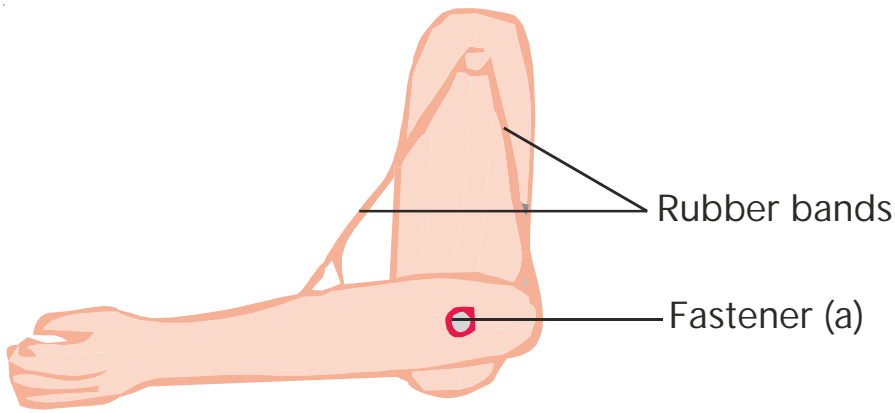

Look at the diagram below carefully. Answer the given questions.

(a) **Which part of our body do the rubber bands represent ?**

(b) **What is the main job of this part of our body as stated in part(a) ?**

2. **Name two types of muscles.**

1. (a) Muscles

   (b) Joint

2. Smooth muscle

   Straited muscle

04

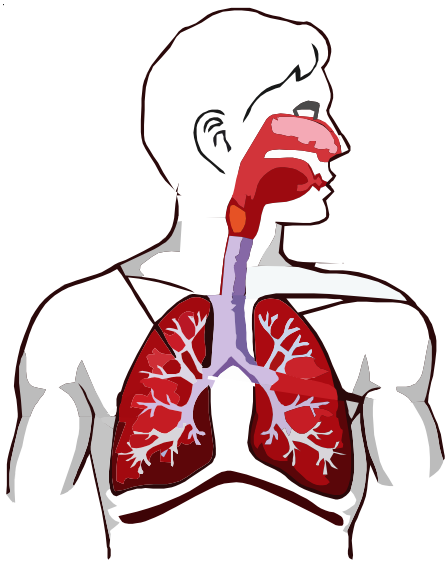

Look at the diagram below carefully. Answer the given questions.

(a) Identify the organ system shown.

(b) Name two Important processes that occur in the organs.

(c) The organs help to remove two substances from the body. What are these organs ?

(a) Respiratory System

(b) (i) Taking in of oxygen

(ii) and giving out of carbondioxide

(c) Lungs

05

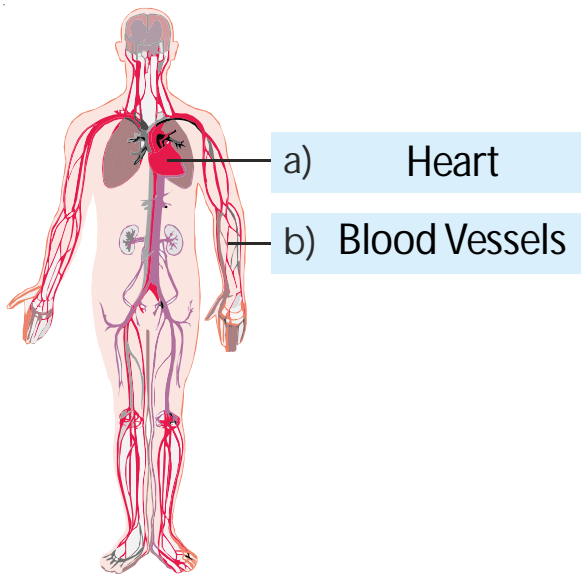

The Circulatary System **system carries blood to different parts of the body.**

Write the names of the main organs of the circulatory system.

Name the following.

1. **The organ that pumps blood to all parts of our body** Heart .
2. **Pipe like tubes which carry blood to all the body parts and back to the heart** Blood Vessels .
3. **Blood vessels that carry blood full of oxygen away from the heart to the body parts** Arteries .
4. **The Blood vessels that carry blood without oxygen to the heart from the various body parts** Veins .