01

Each circle of letters makes up a familiar eight-letter word, related to teeth, food components and microbes written in either the clockwise or anti-clockwise direction. A keen eye can make out all six words in one minute. A genius can do it in thirty seconds. Find out how fast you can do it ?

1

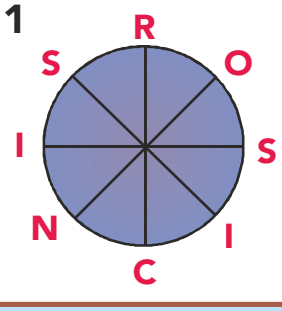

2

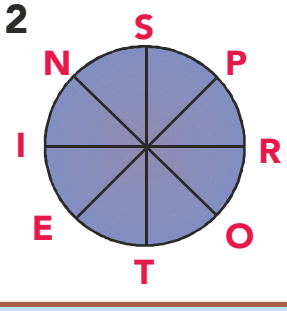

3

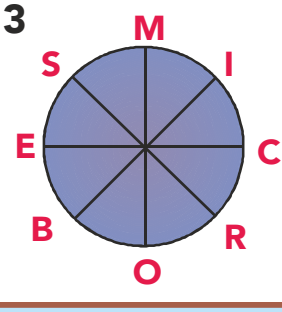

4

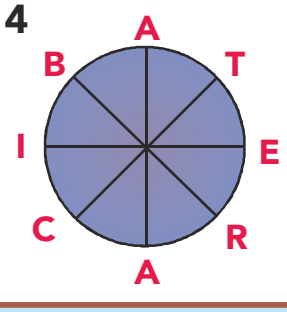

5

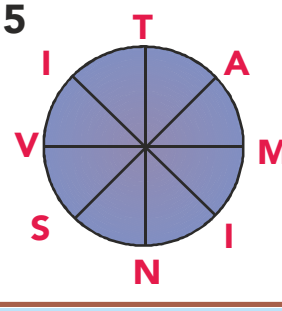

6

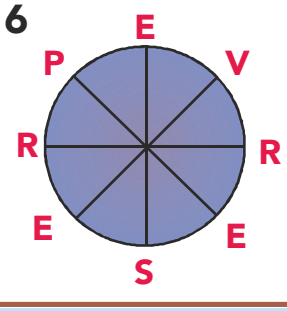

02

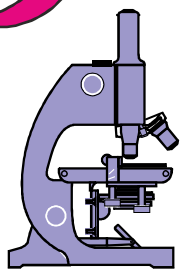

Complete the following statements with an appropriate word/term to be filled in the blank space(s).

milk germs yeast useful harmful tiny diseases plankton organisms microscope microorganism(s) small living things

1. **Micro means _____.**
2. **Organisms means _____.**
3. **_____ means tiny living things.**
4. **Microorganisms are too _____ for us to see with our naked eyes.**
5. **We need to use a _____ to see microorganisms.**
6. **A bacterium is a _____.**
7. **Some bacteria are _____ to people. They cause _____ such as diarrhoea and sore throat. Bacteria that cause diseases are called _____.**
8. **Most microorganisms are _____ to people.**
9. **_____ is a microorganism that makes bread fluffy.**
10. **Some bacteria turn _____ into cheese or yoghurt.**
11. **_____ is a layer of microscopic animals and plants on the surface of seas.**
12. **Many sea _____ feed on plankton.**

03

1.

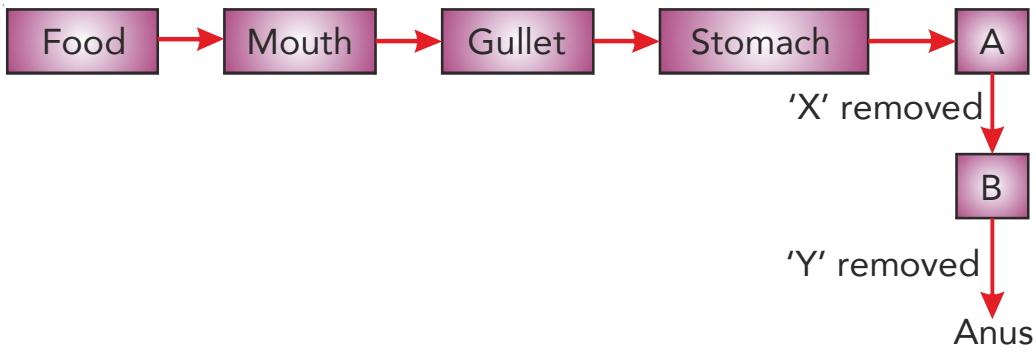

The flowchart shows the path taken by the food we eat.

(a) What do the letter "A" represents:

What do the letter "B" represents:

(b) What do the letter "X' and "Y" represent ?

2. **(a) What is digestion ?**

(b) In which parts of the body is food digested ?

Your solution here:

04 Give One Word.

Minerals important for strong teeth

The white substance that covers our teeth

The arrangement of the teeth in a particular species.

Teeth that help in cutting and biting the food

Teeth that are used for tearing the food are called canines.

Teeth that help in crushing and chewing the food

Teeth that help in chewing and grinding the food

The upper part of the tooth that we see

The part of the tooth inside the gums

A sticky yellow layer of germs that forms on the teeth

05

I.

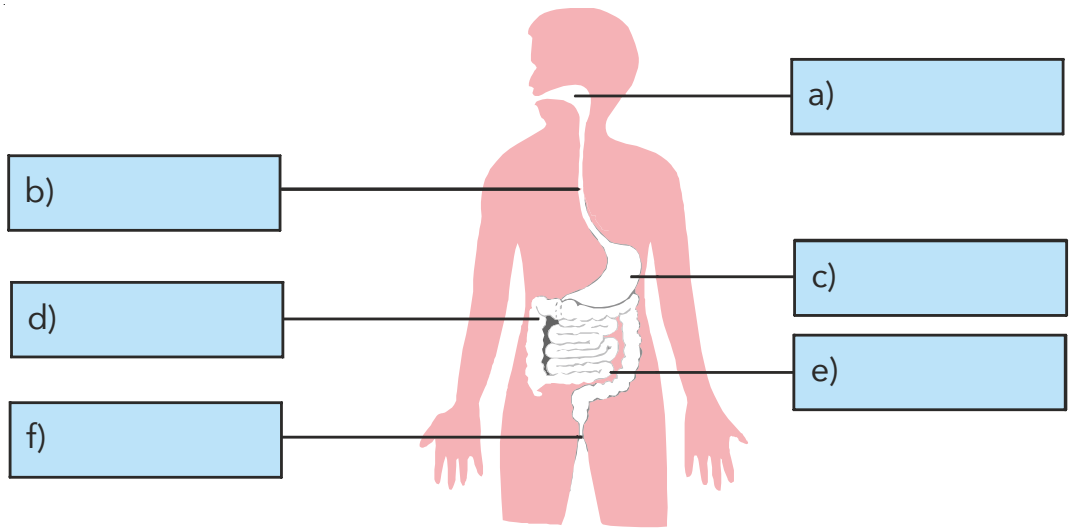

Look at the diagram below. Fill in the names of the parts of the body.

II. Read the statements below carefully. In the blank next to each statement, write the letter that represents the organ described by the statement.

(A)	Nutrients from digested food enters the blood here	
(B)	A mixture of undigested food and water is found here	
(C)	Food is churned and broken down into smaller substances here	
(D)	Solid waste leaves the body here	